Ordering numbers

1 **a)** What numbers are shown?

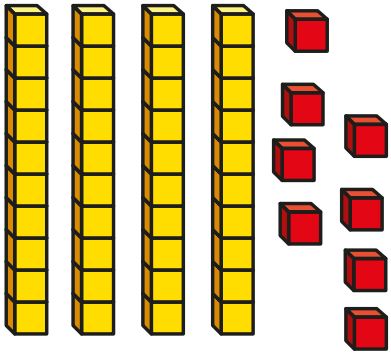

48

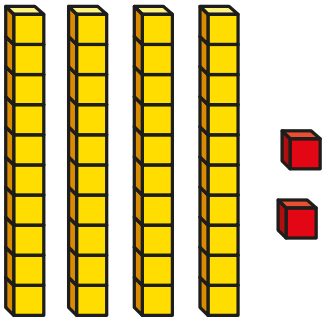

42

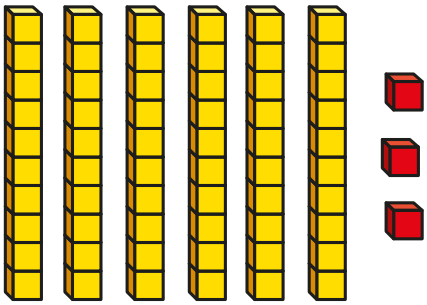

63

b) Write the numbers in order.
Start with the smallest.

42	48	63
smallest		greatest

2 Three hens lay these eggs.

Hen 1	Hen 2	Hen 3
10 eggs 10 eggs 10 eggs	10 eggs 5 eggs	10 eggs 10 eggs 10 eggs 10 eggs 10 eggs 3 eggs

Put the number of eggs in order.
Start with the greatest number.

53	30	19
greatest		smallest

3

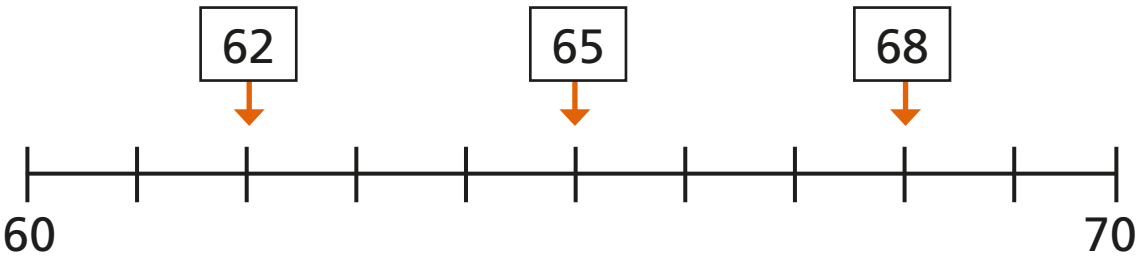

Three numbers are labelled on a number line.

Write the numbers in order.
Start with the smallest number.

62	65	68
smallest		greatest

4 Put the numbers in order.
Start with the smallest number.

a) 53, 58, 47 — 47, 53, 58

b) 19, 83, 7 — 7, 19, 83

5 Tick all the numbers between 80 and 100

72 **95** ✓ **11** **85** ✓ **9**

© White Rose Maths 2020